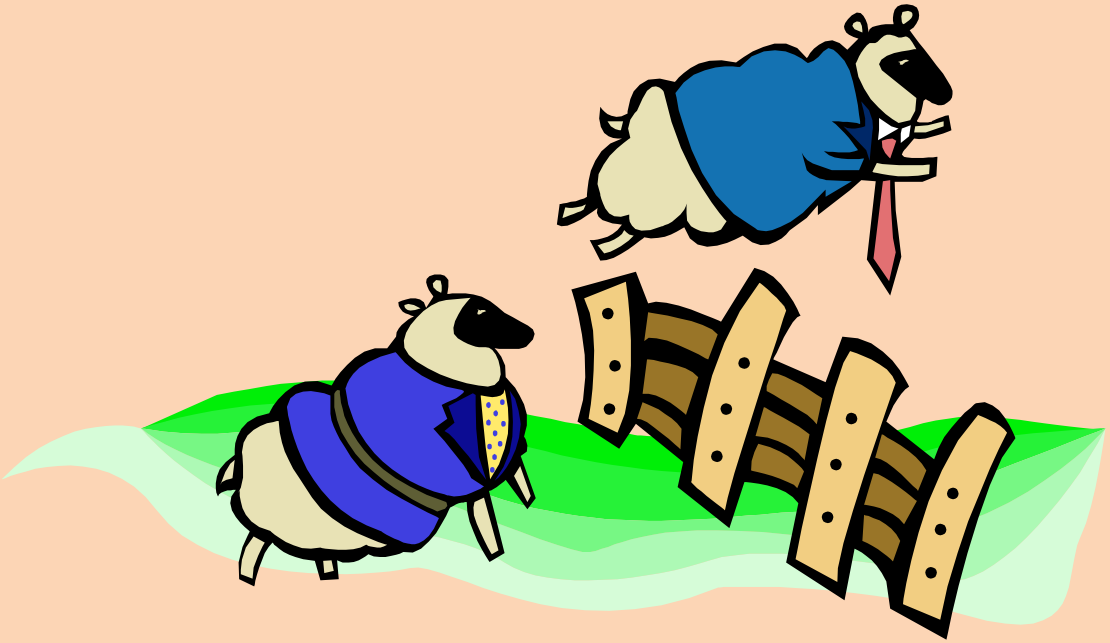

Count the objects

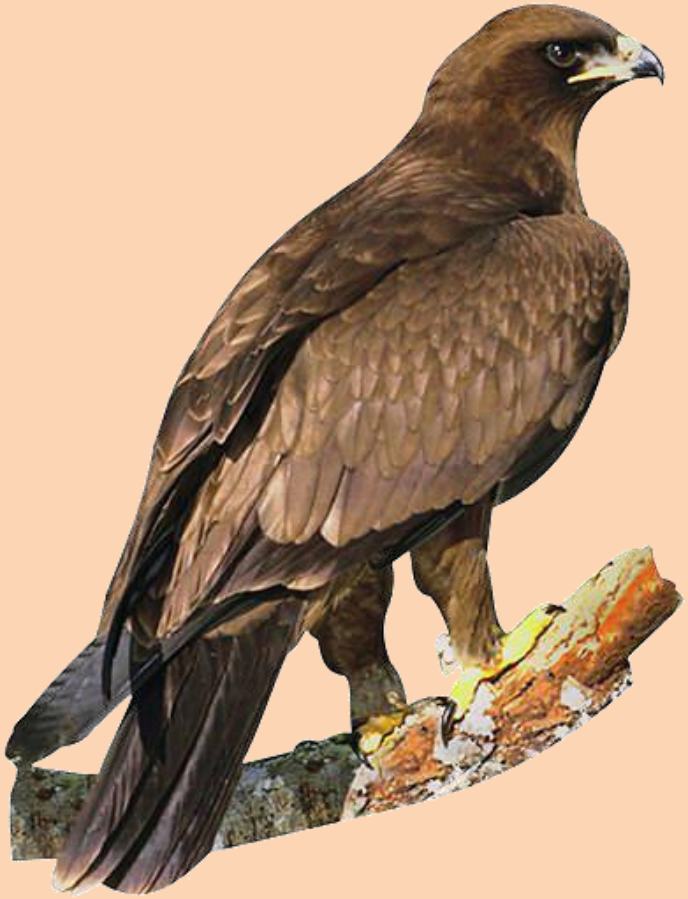

1 One

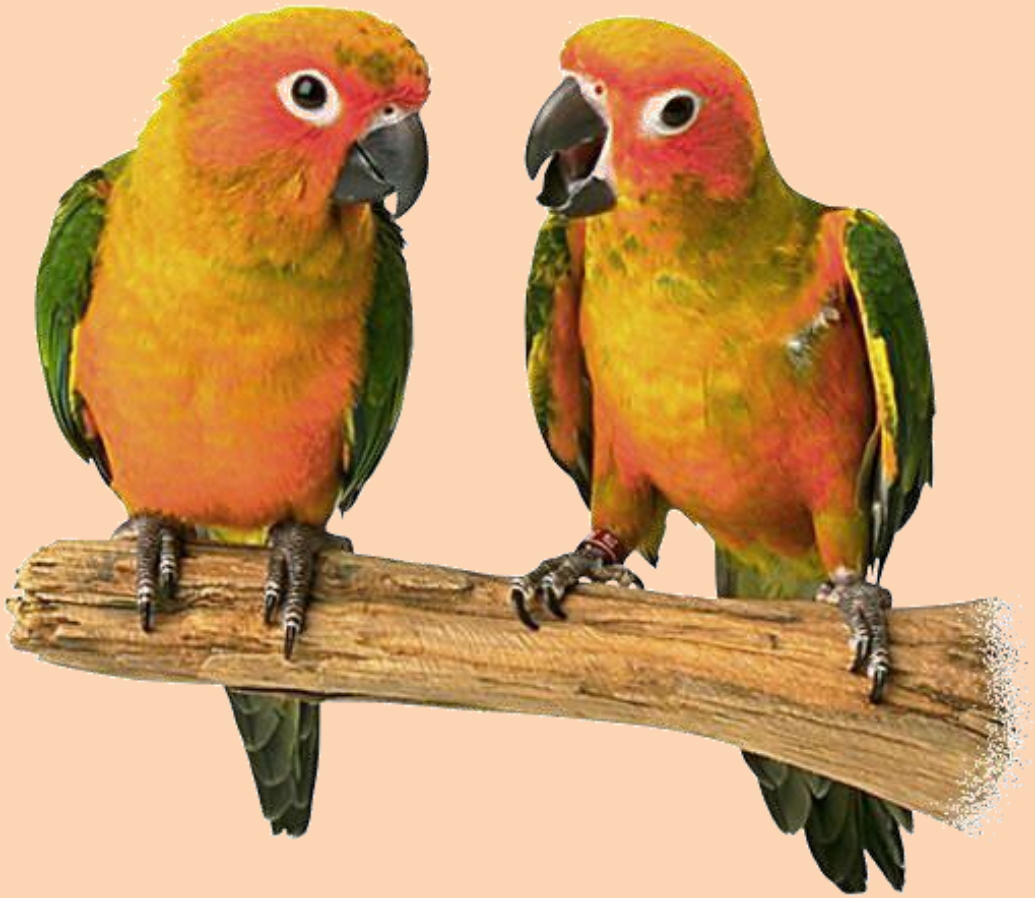

2 Two

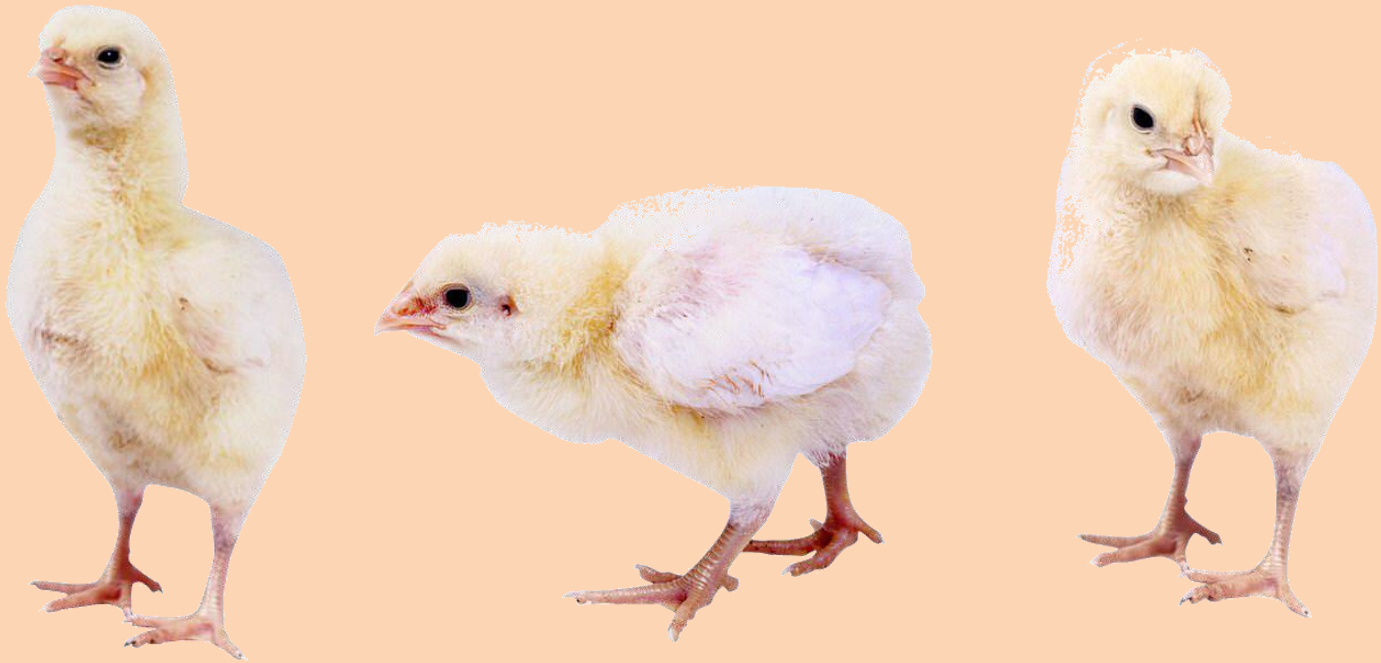

3 Three

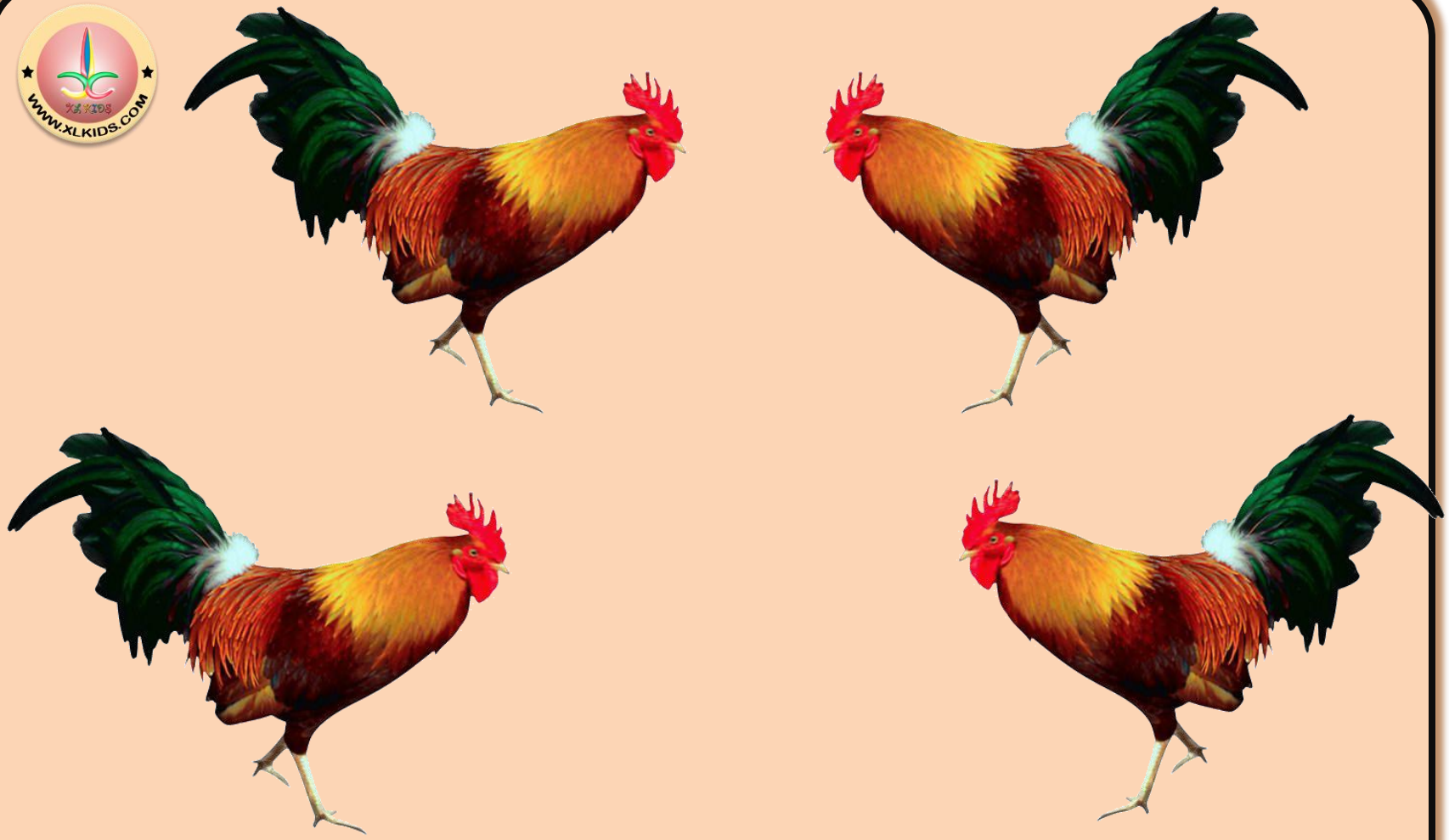

4 Four

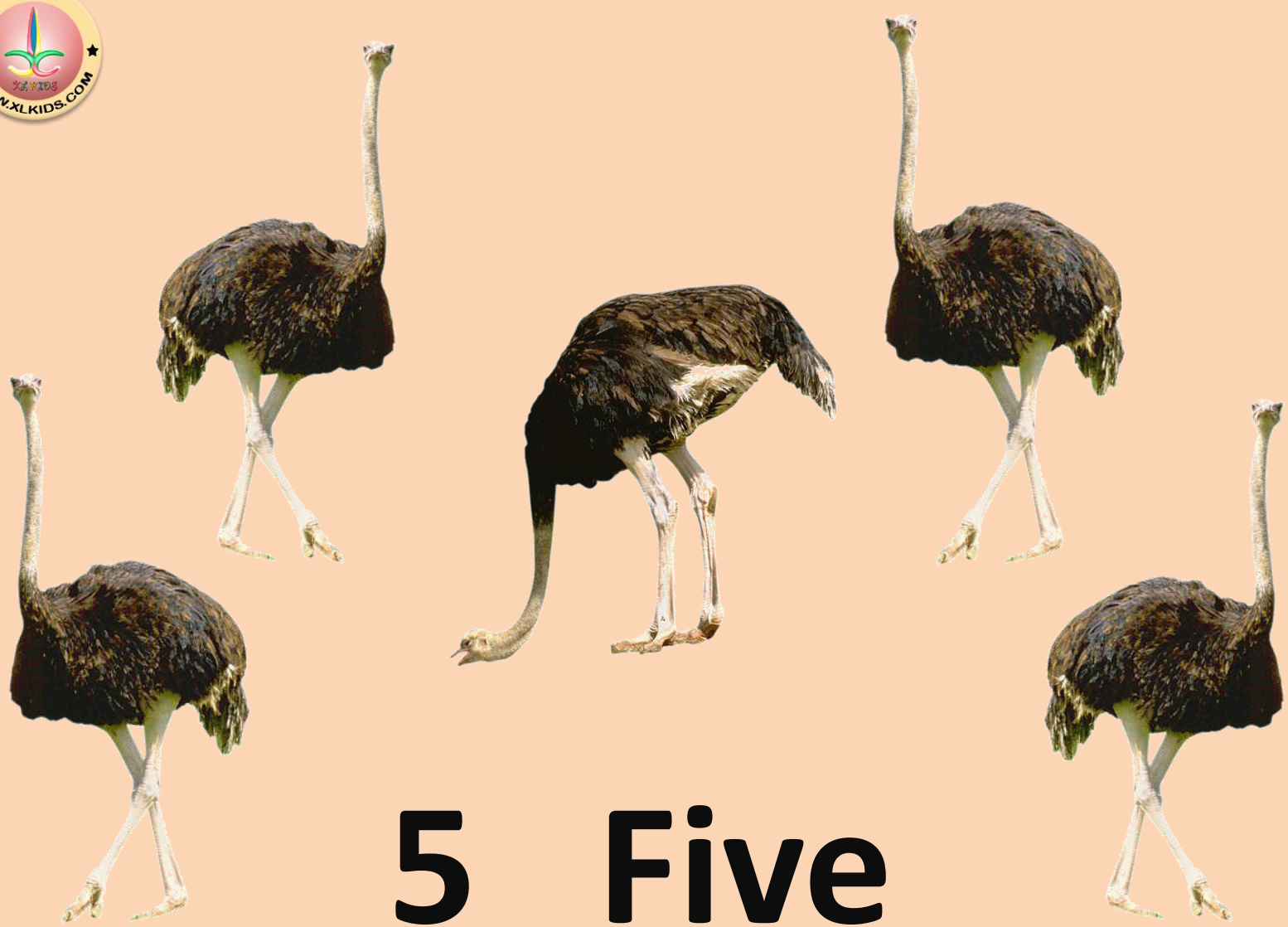

5 Five

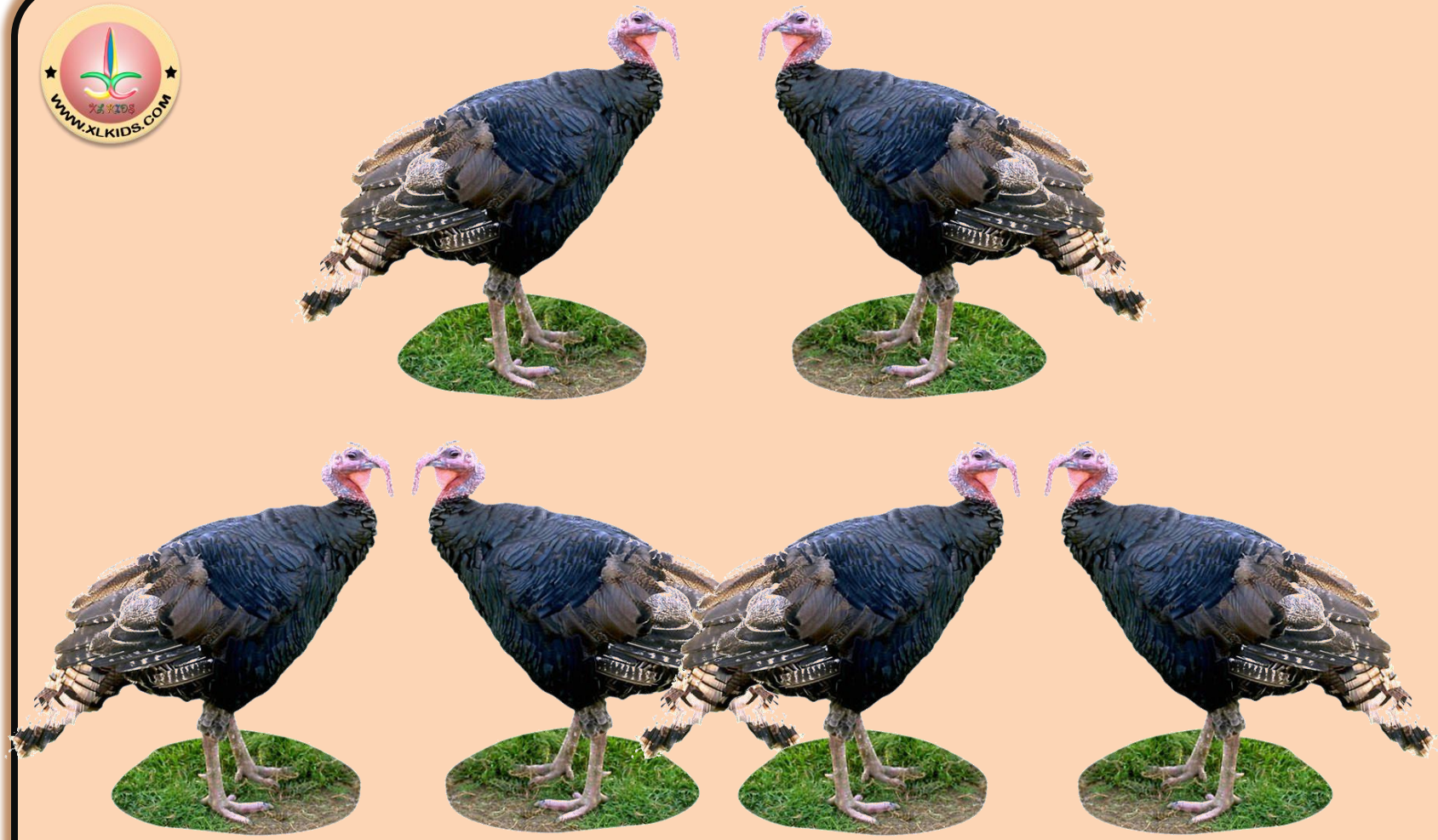

6 Six

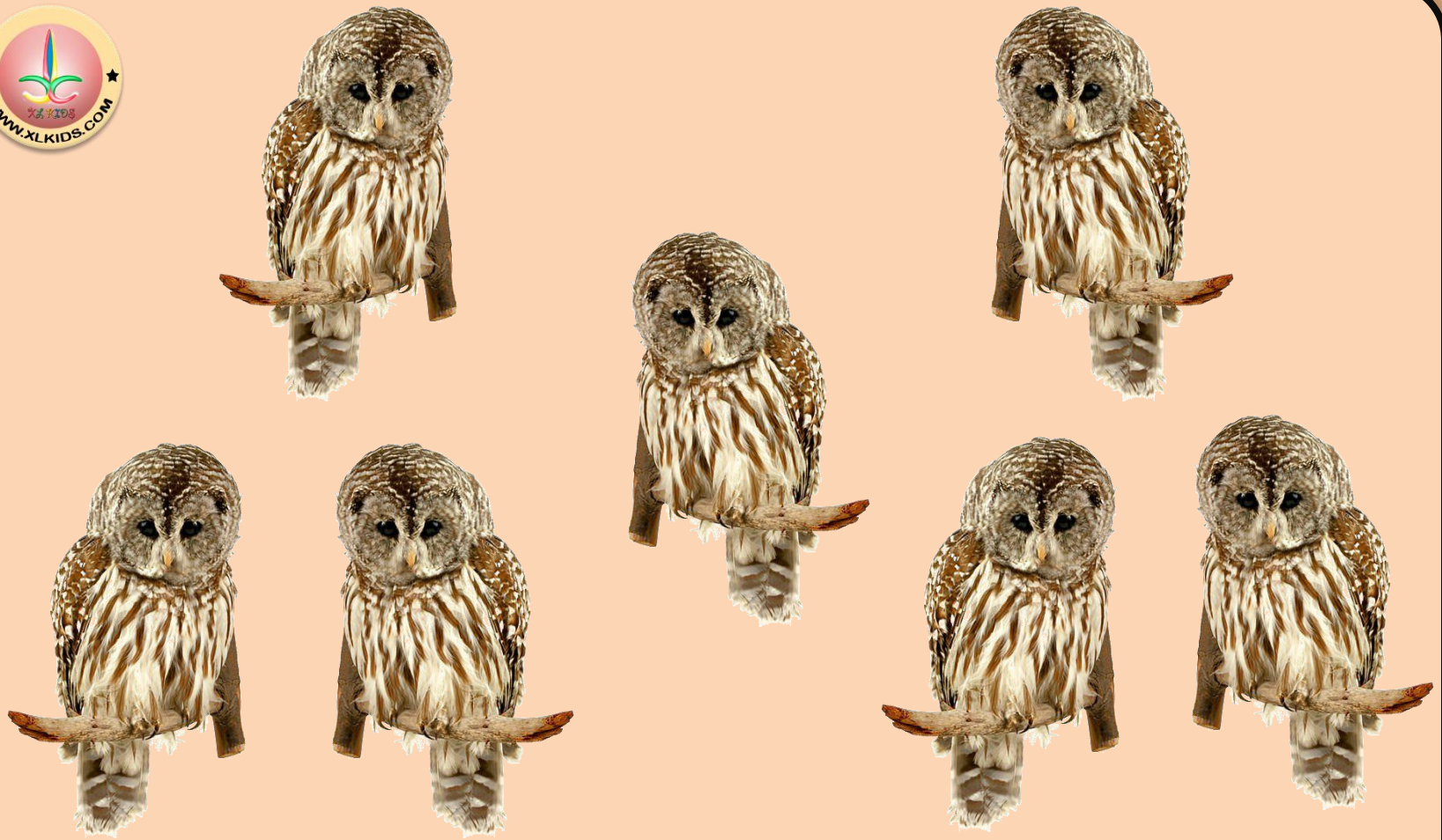

7 Seven

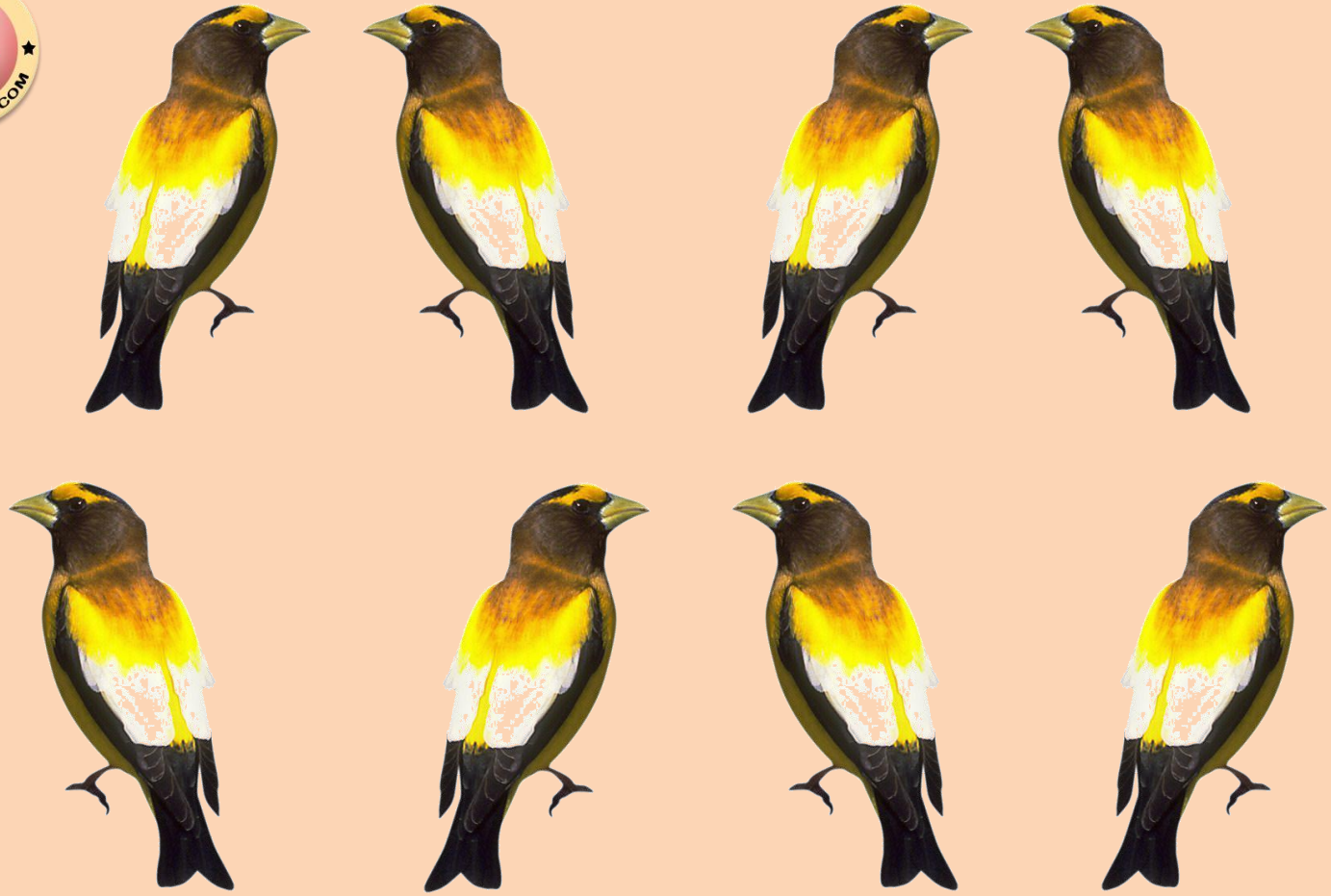

8 Eight

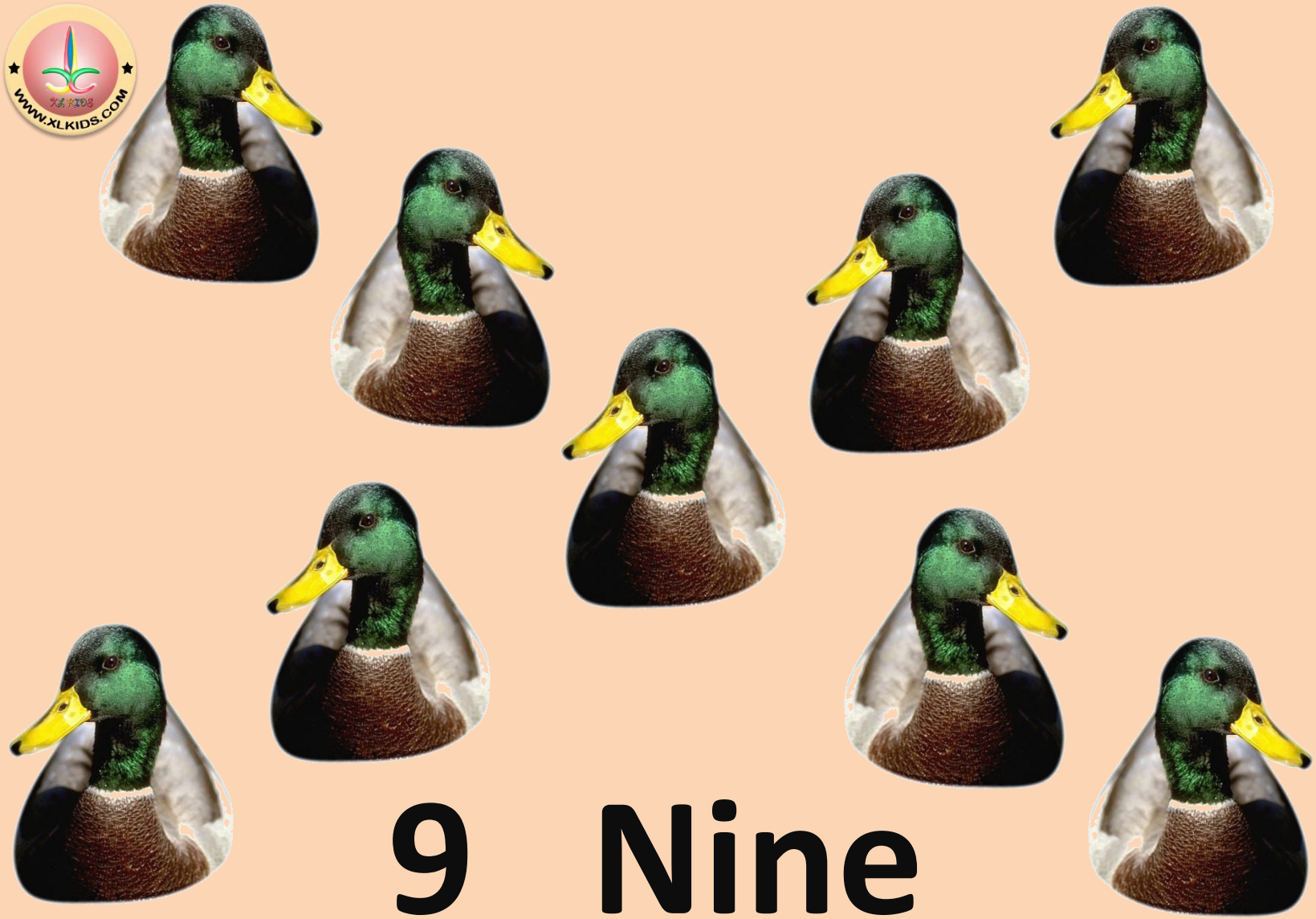

9 Nine

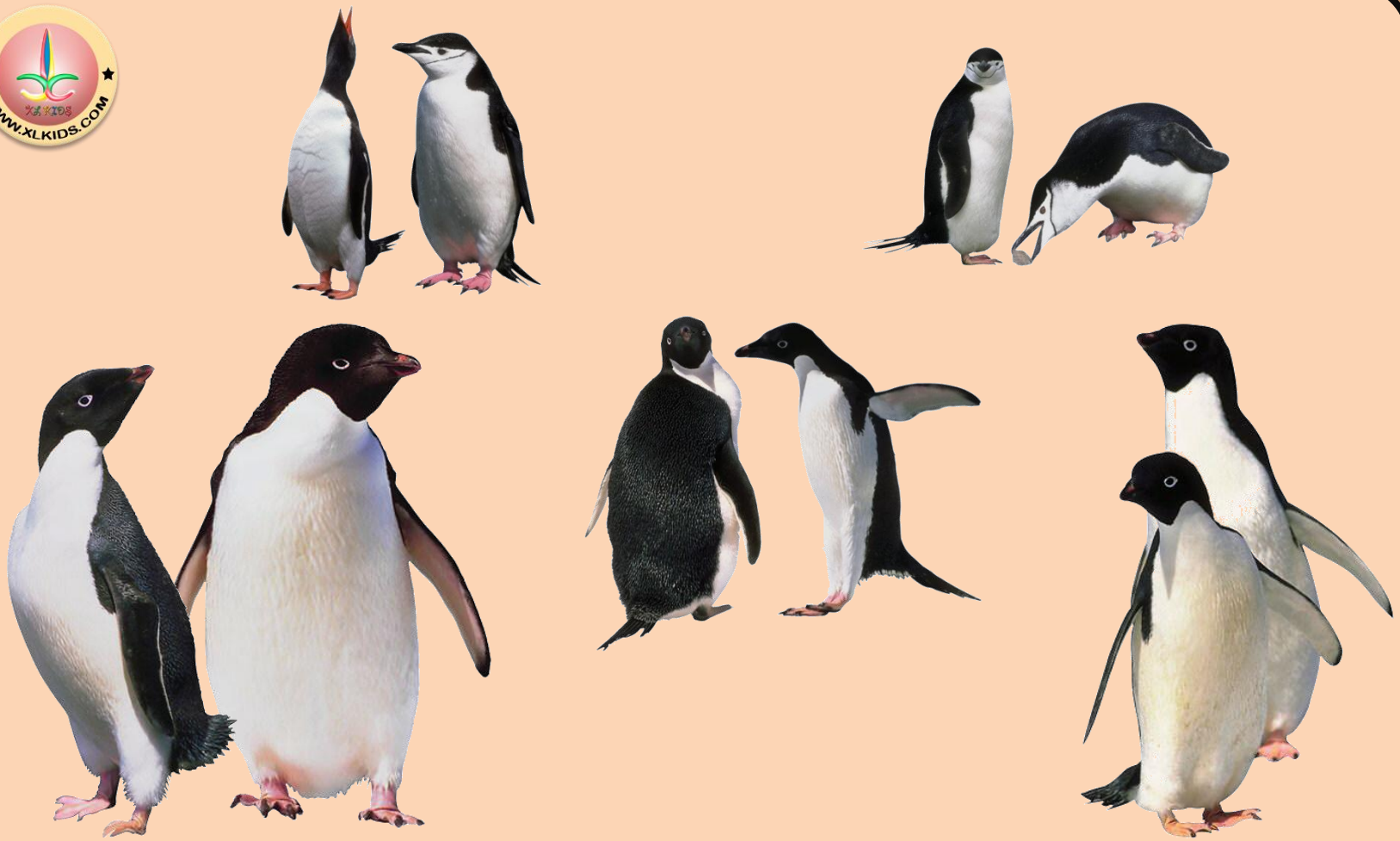

10 Ten