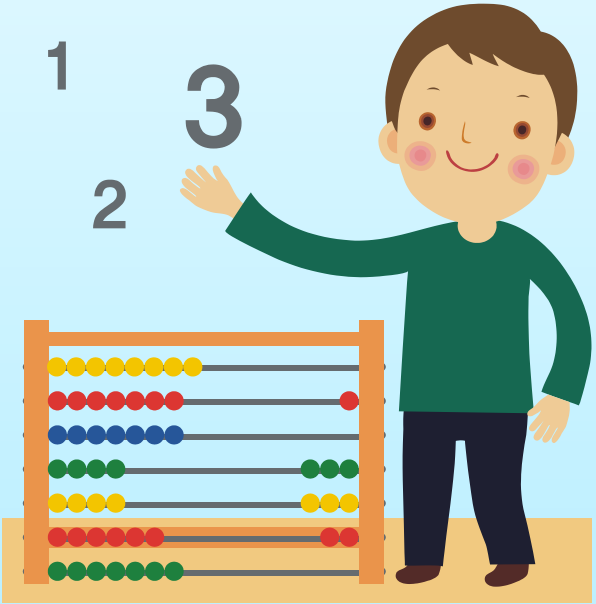

Count the objects

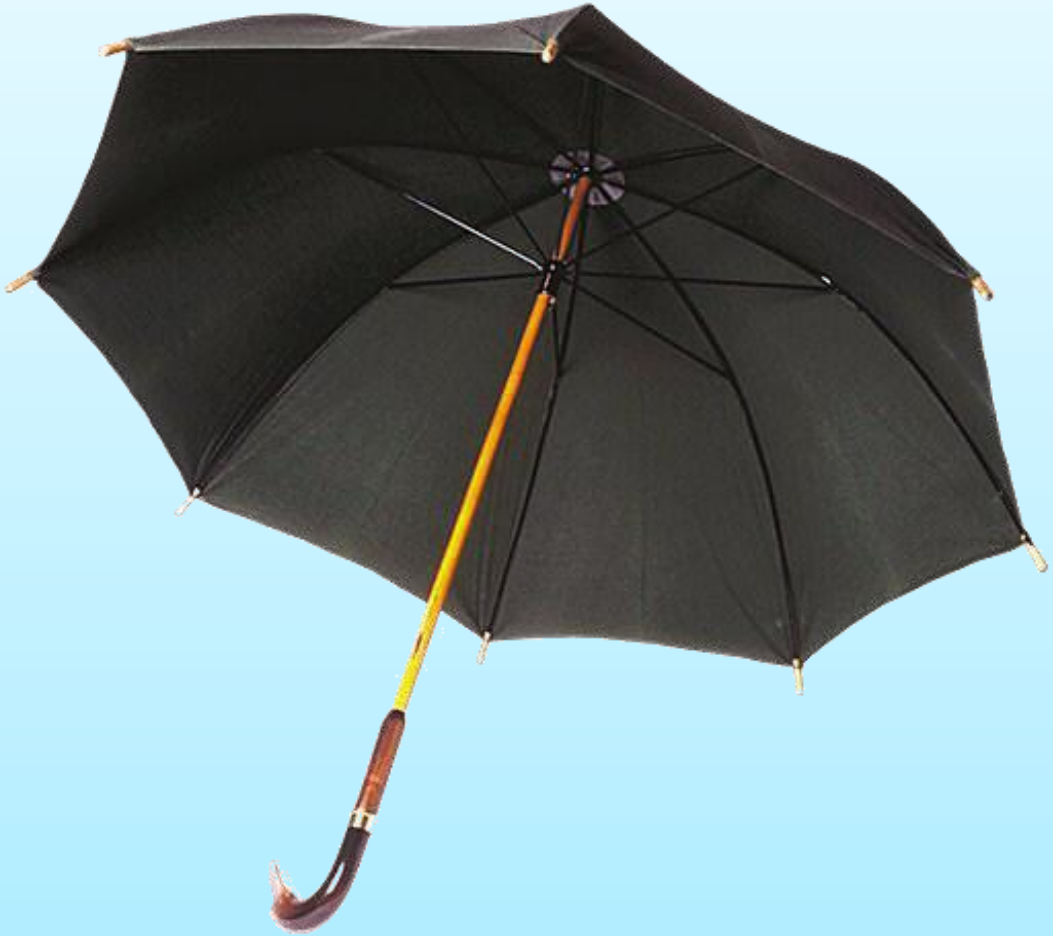

1 One

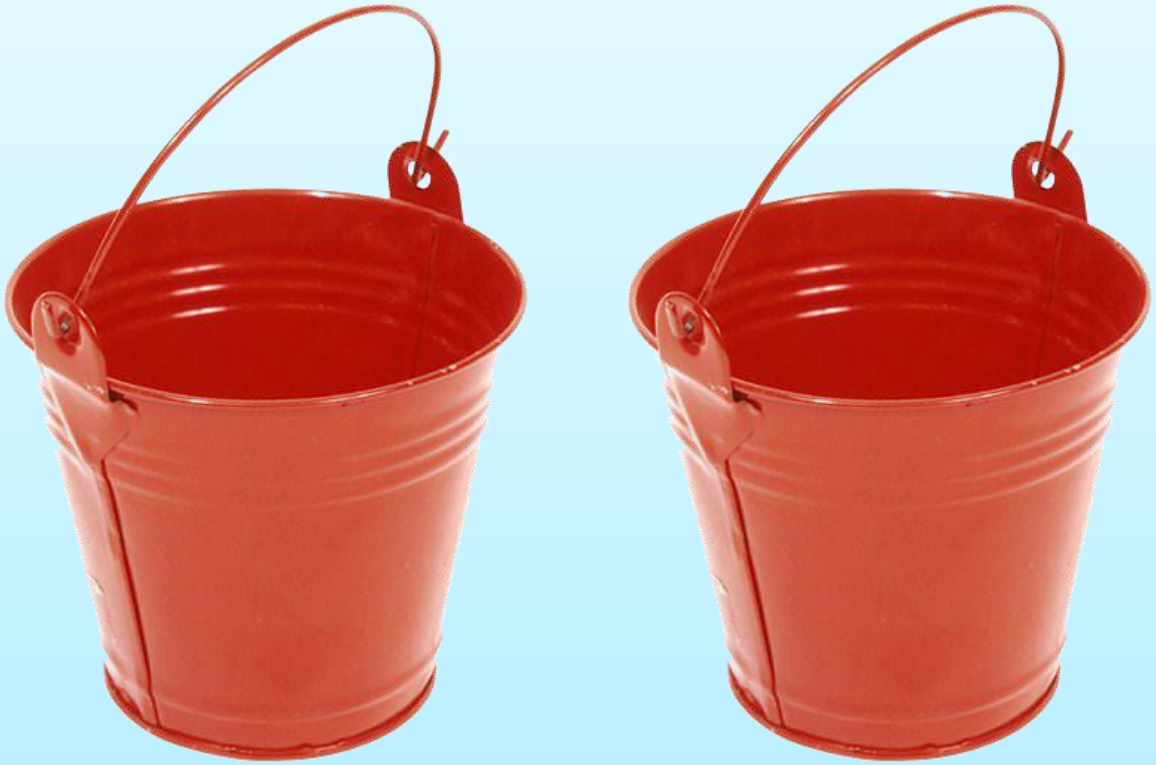

2 Two

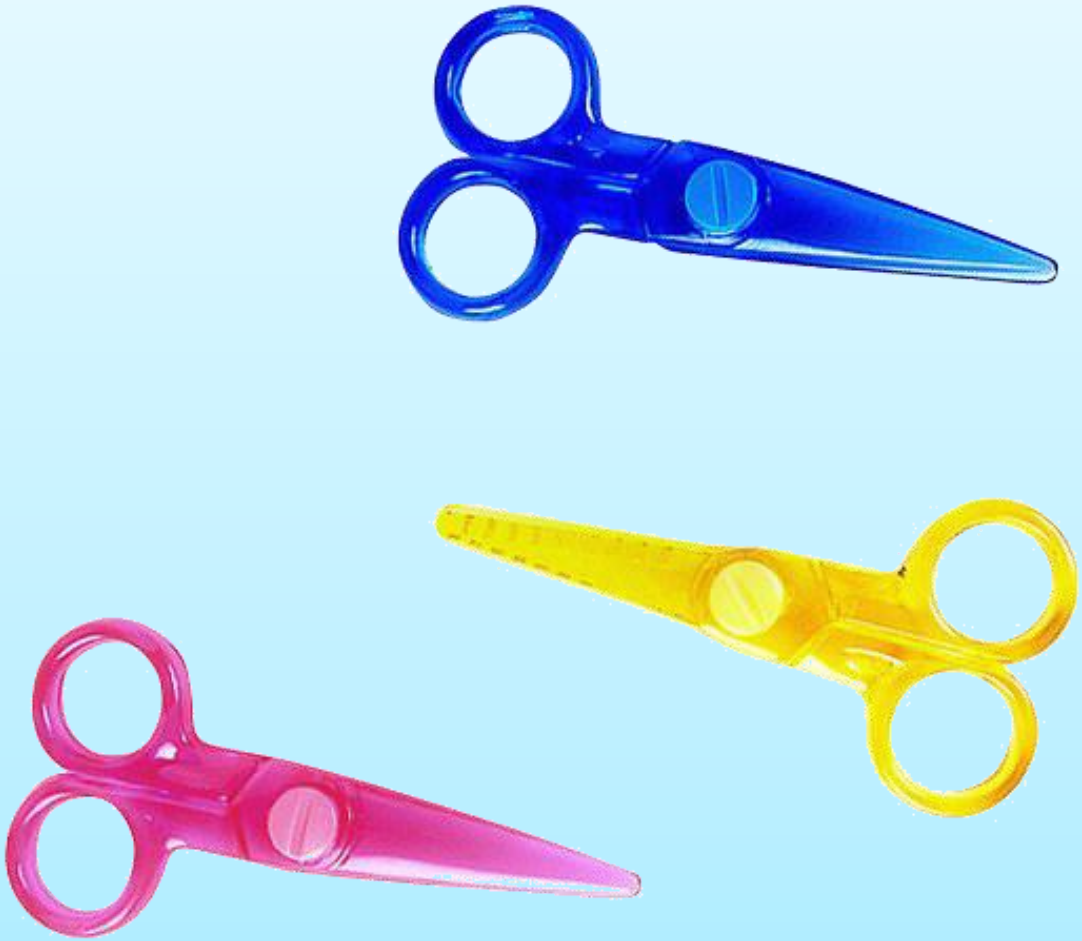

3 Three

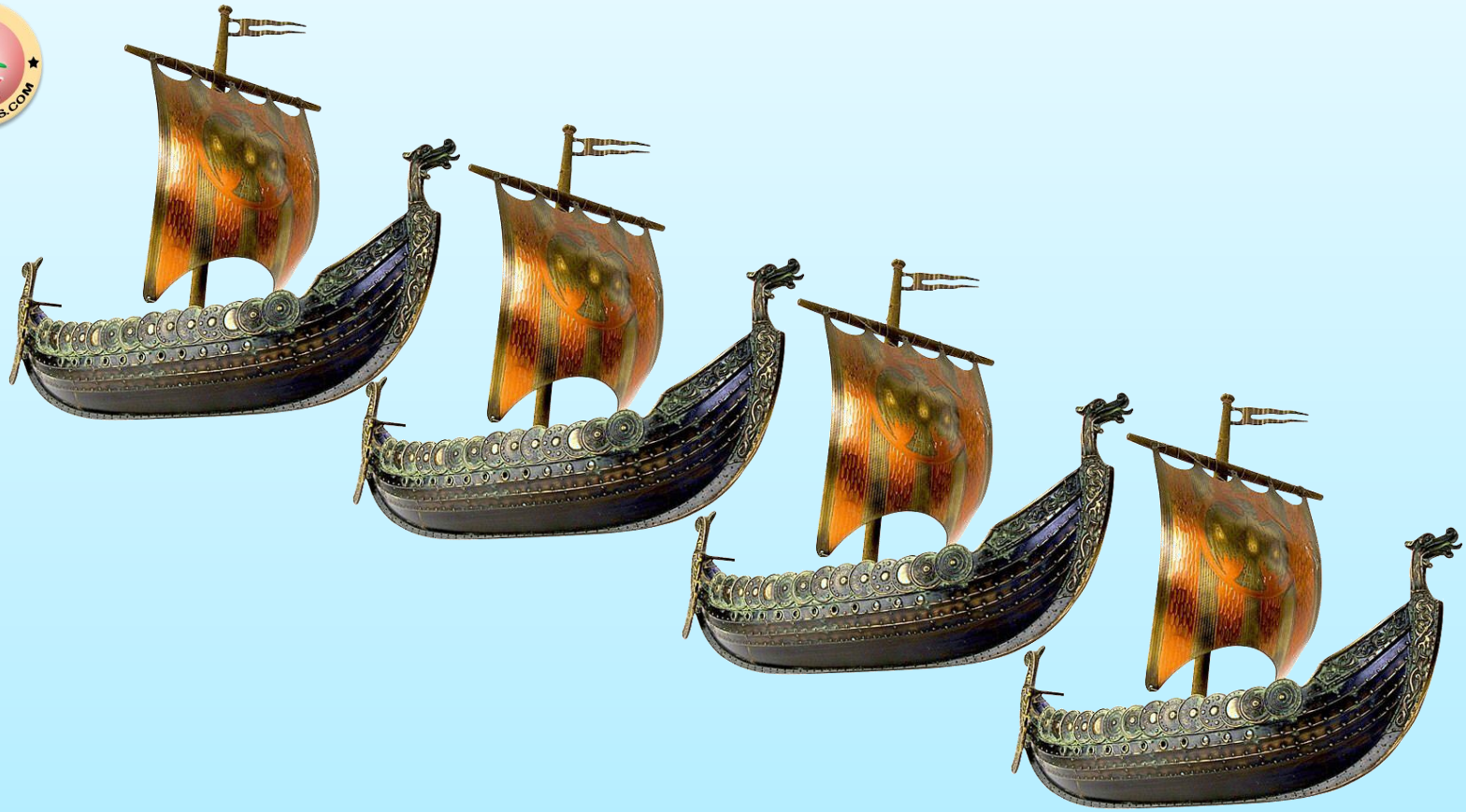

4 Four

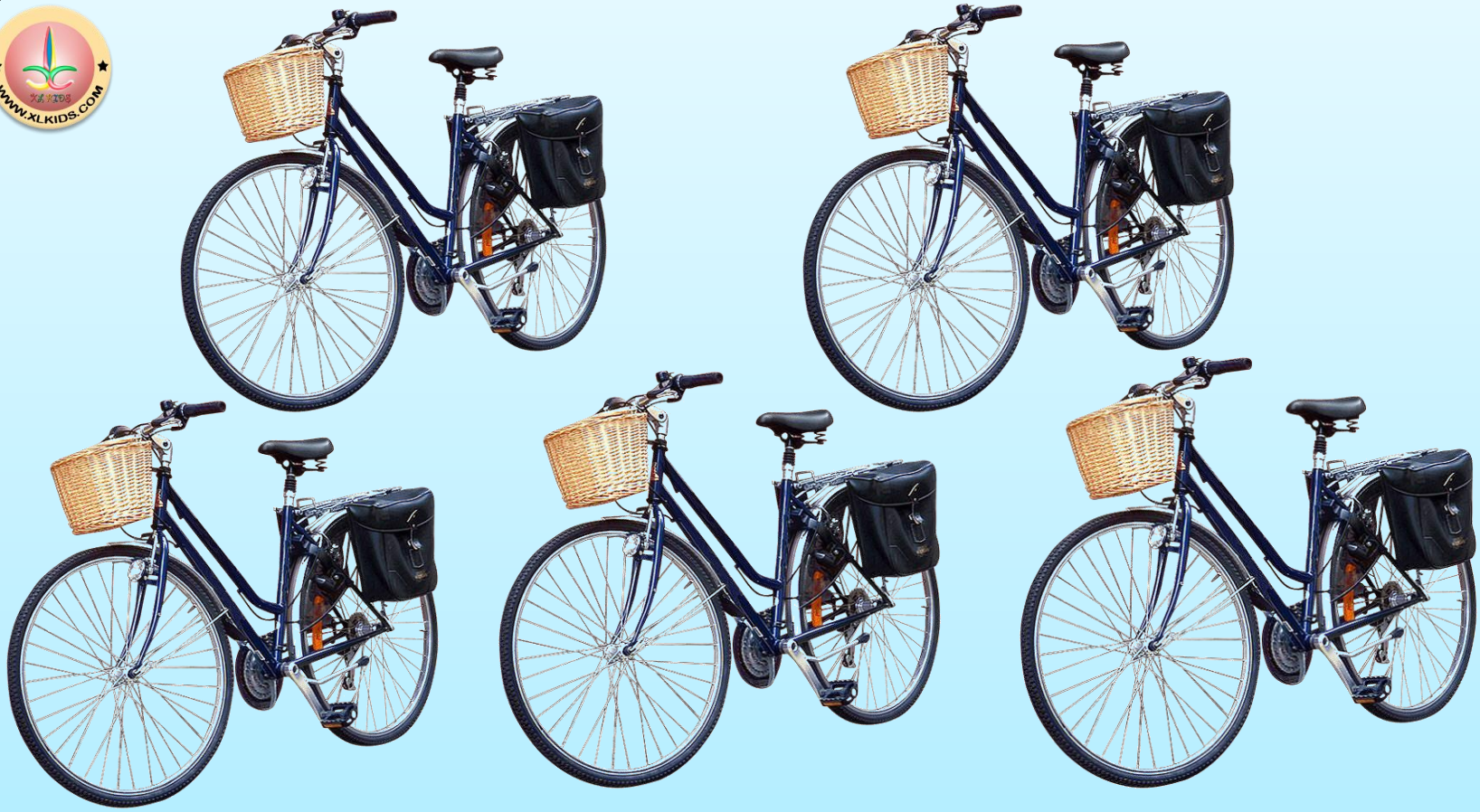

5 Five

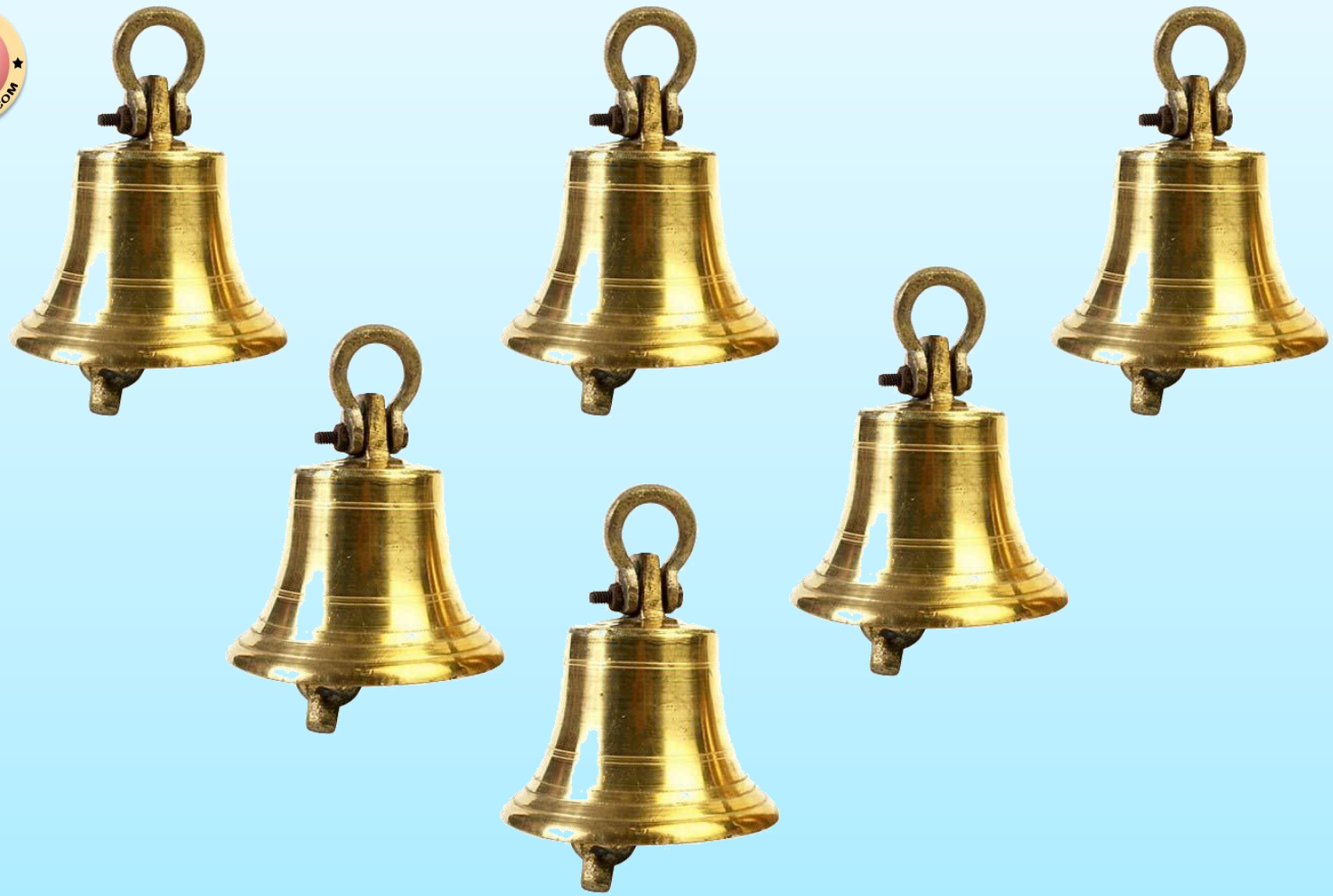

6 six

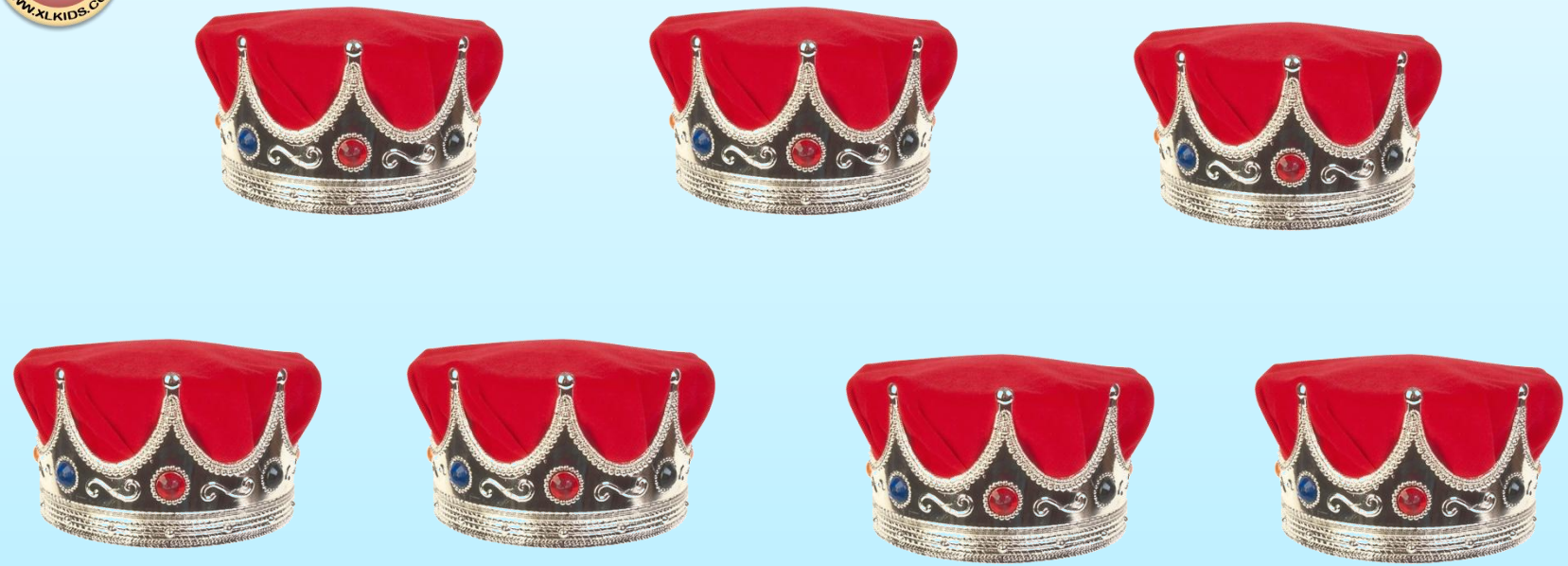

7 Seven

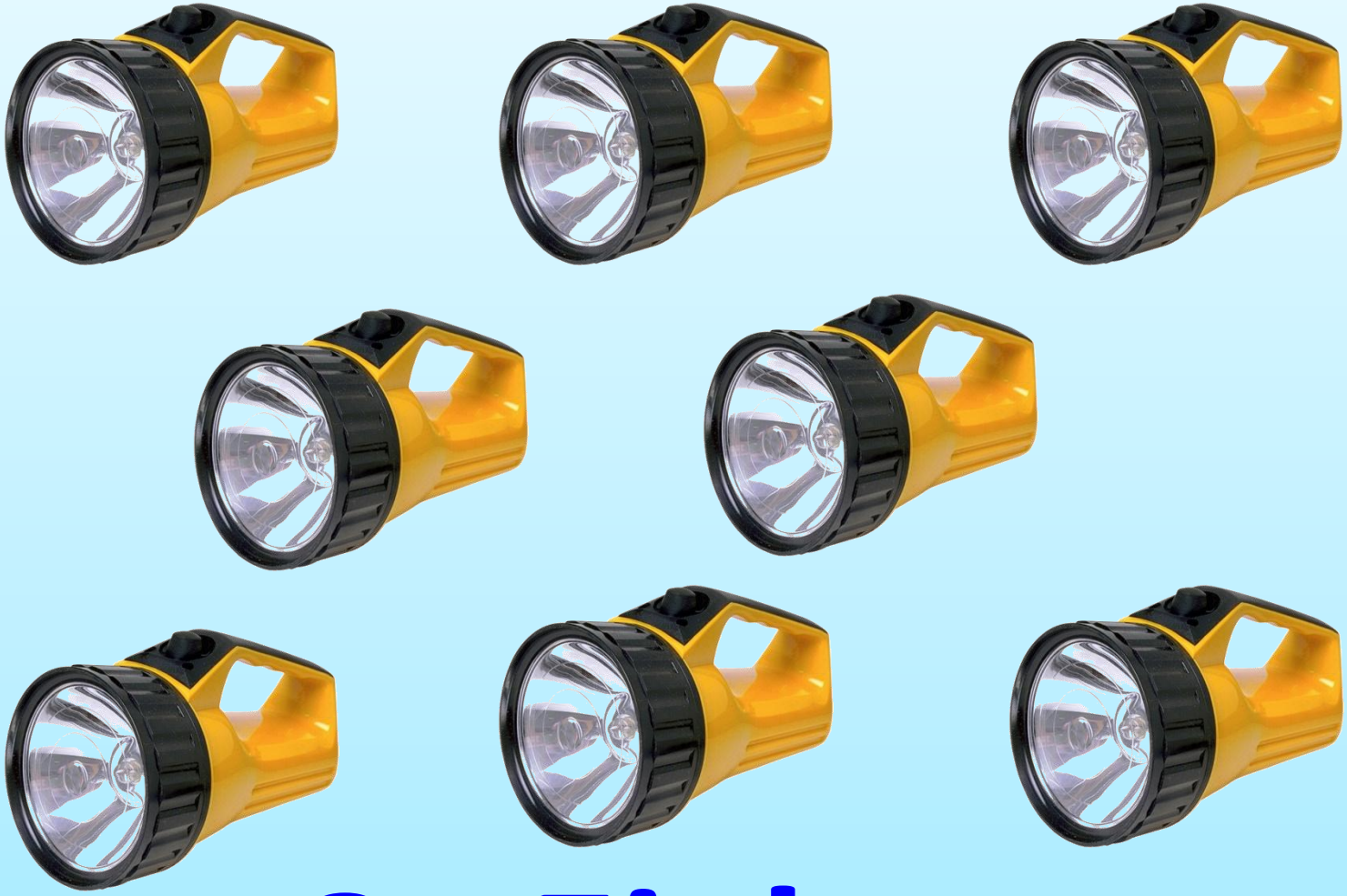

8 Eight

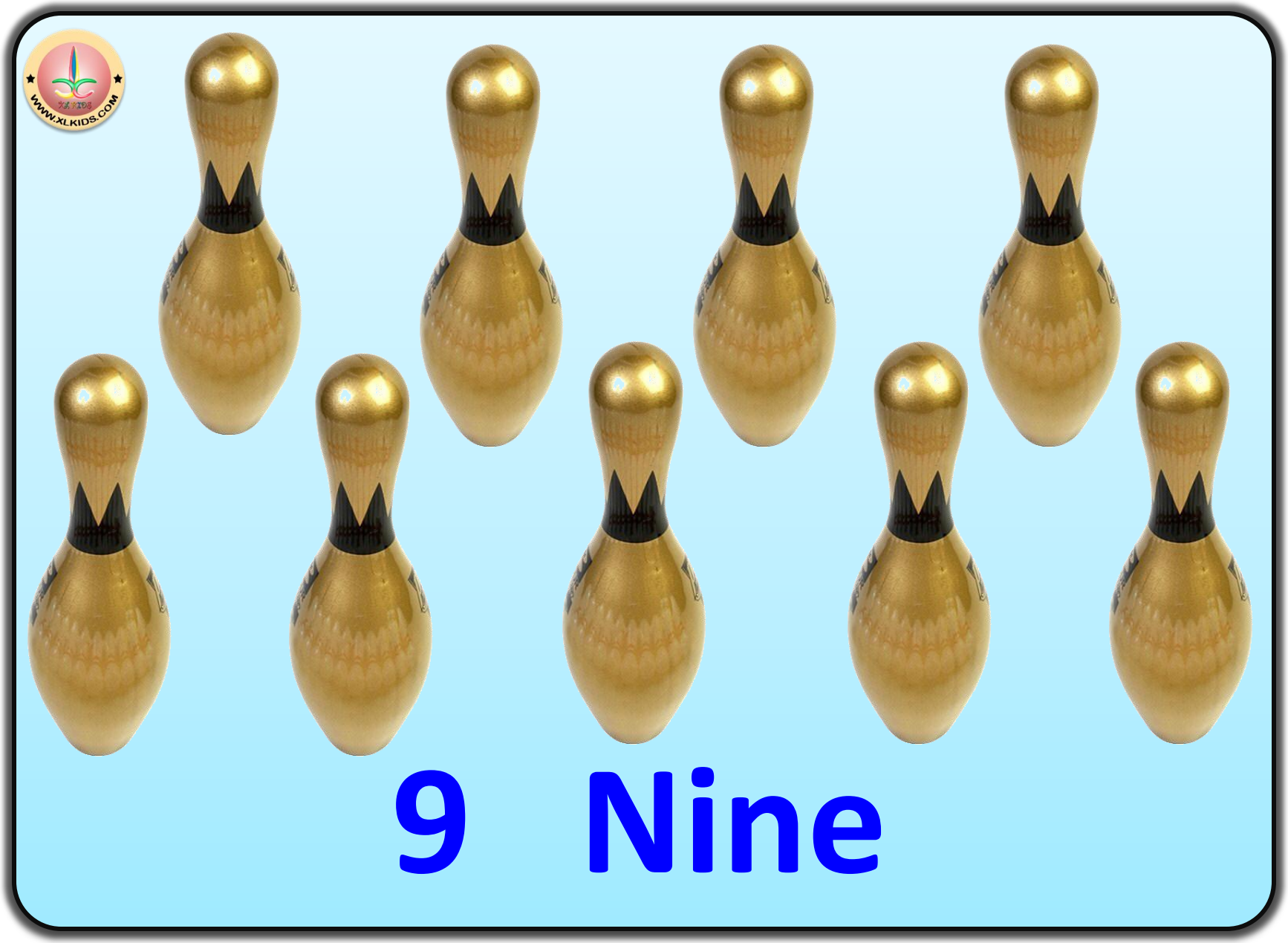
9 Nine

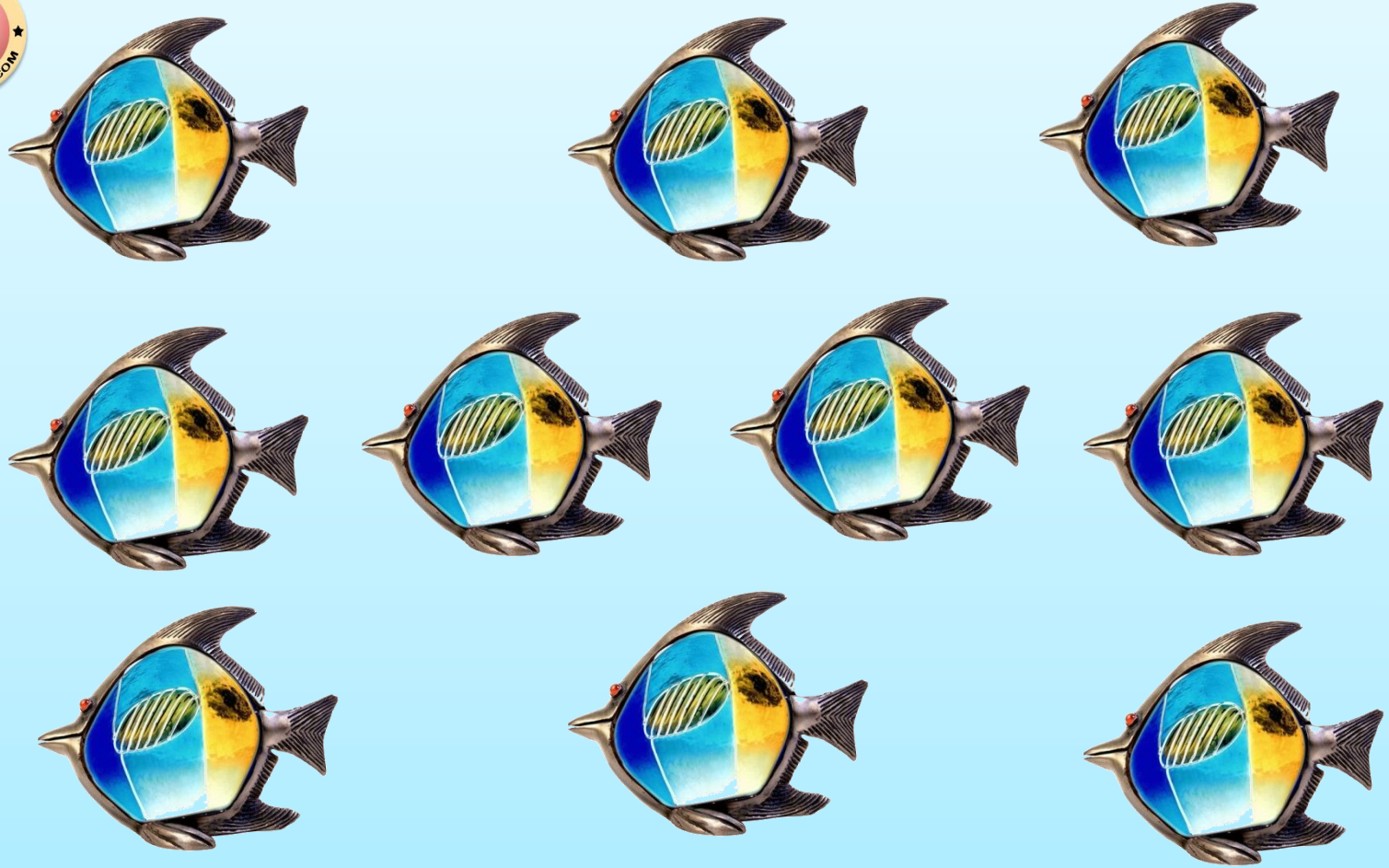

10 Ten